Name _____

For each problem, draw a line to the clock that shows the same time.

1

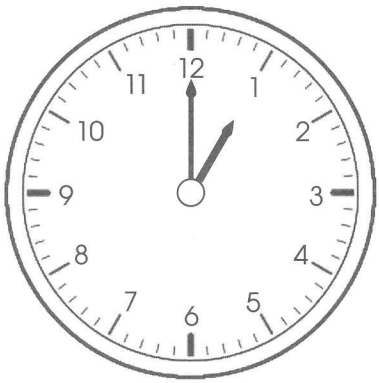

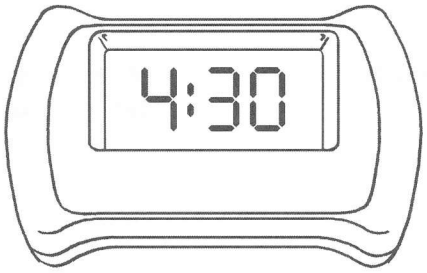

2

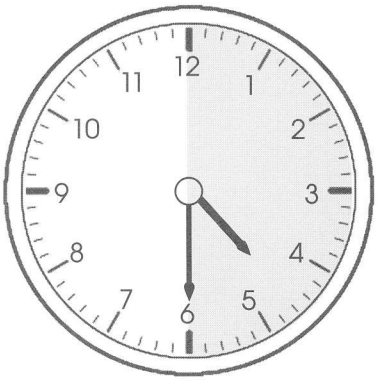

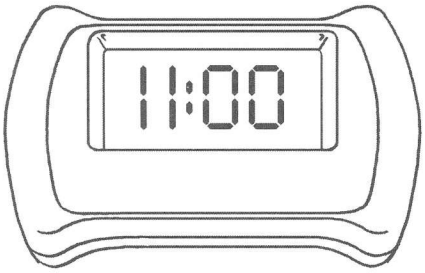

3

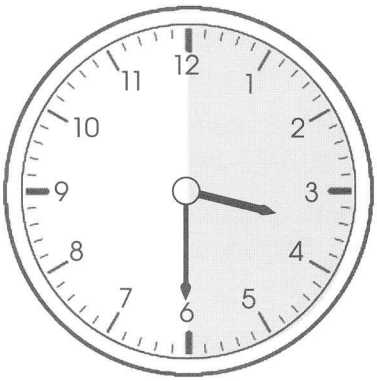

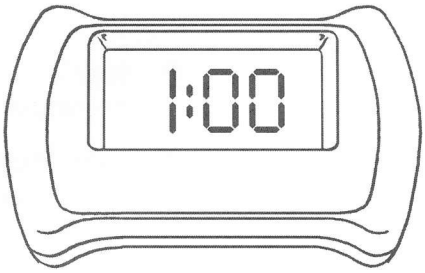

4

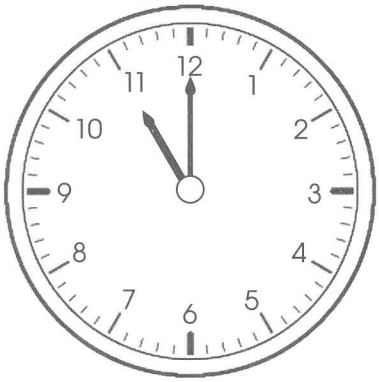

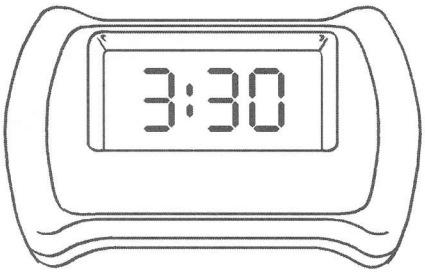

☆ **Circle a time when you are not at school.**

Name _____

For each problem, look at each clock. Tell and write the time.

1

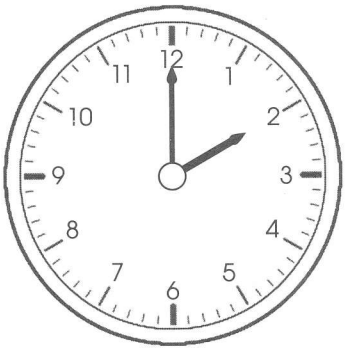

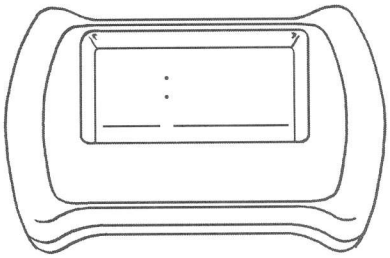

2

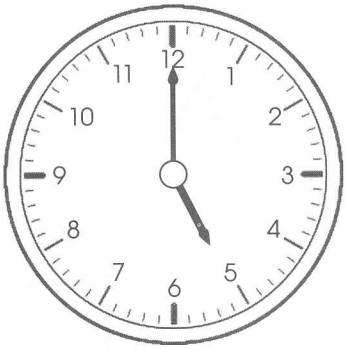

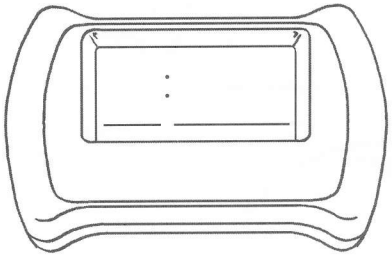

3

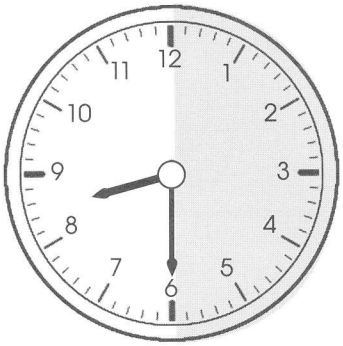

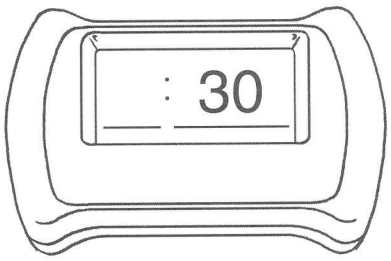

4

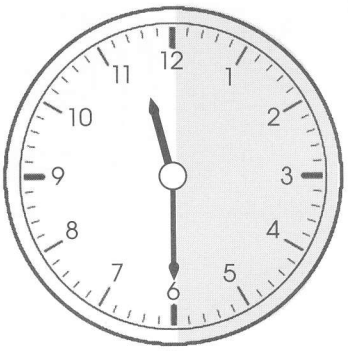

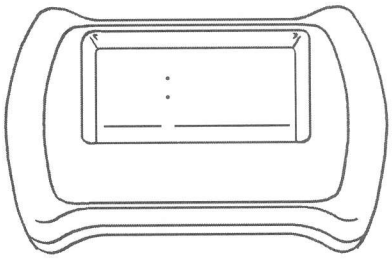

☆ **Tell how you know when it is 2 o'clock.**

Name _____

For each problem, look at each clock. Tell and write the time.

1

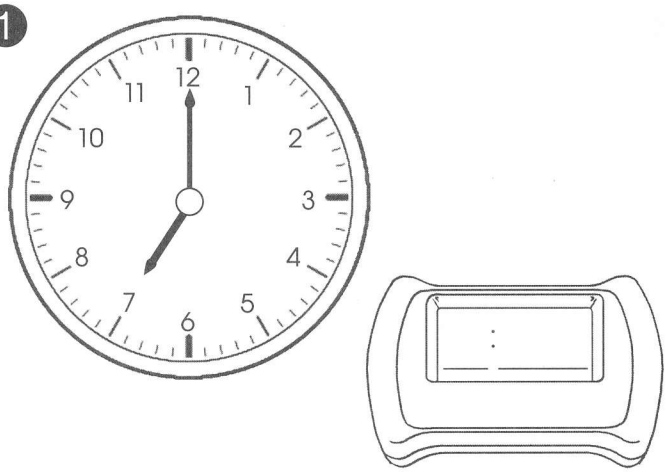

2

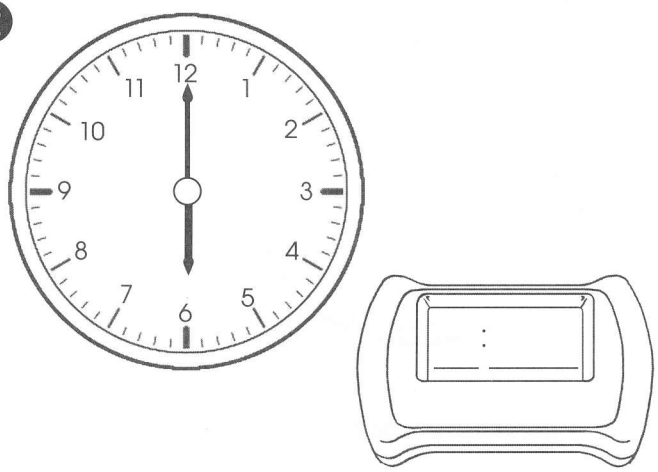

3

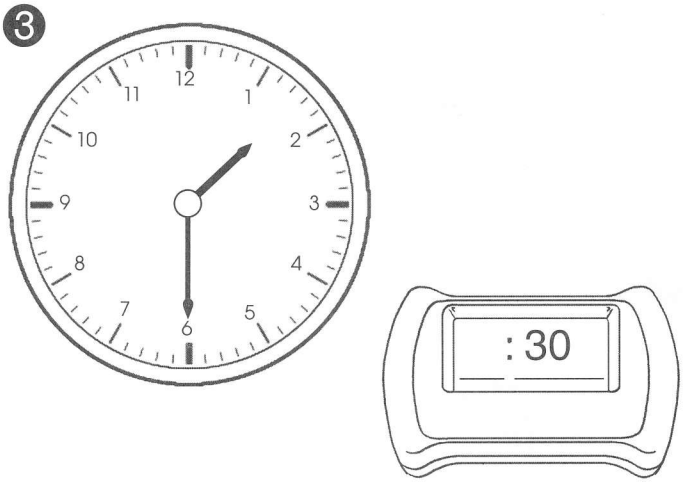

4

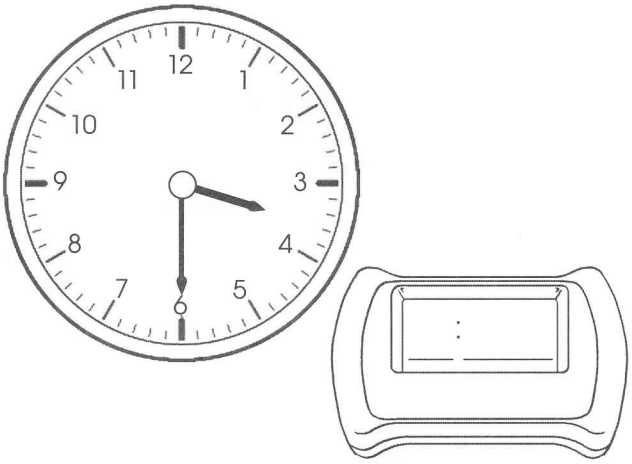

5

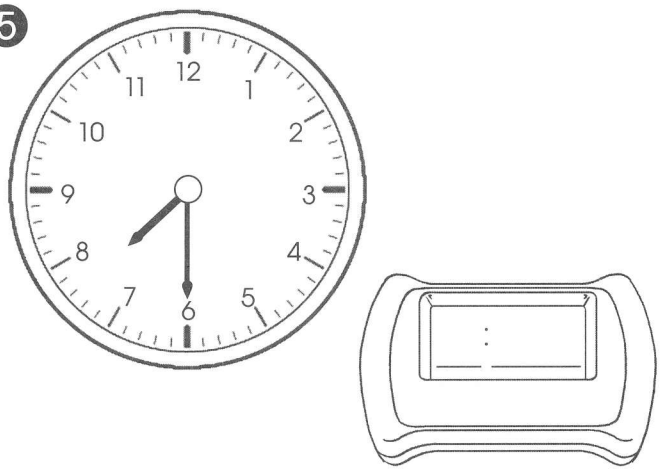

6

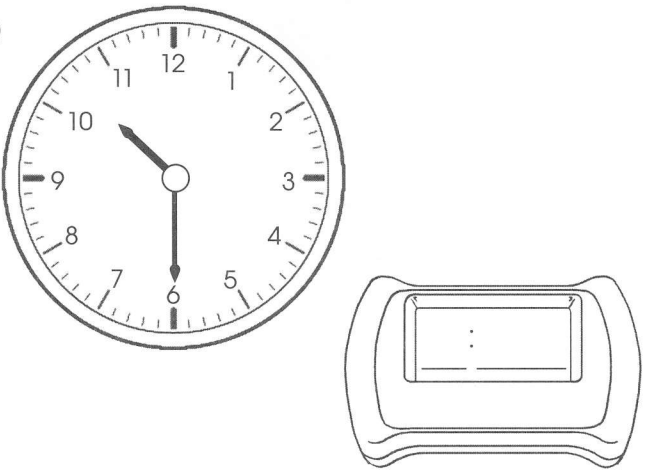

☆ **Tell how you know when it is 1:30.**

Solve.

1.

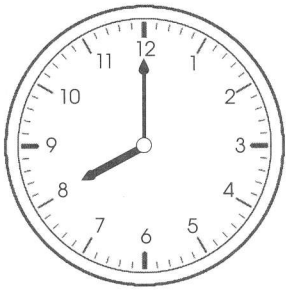

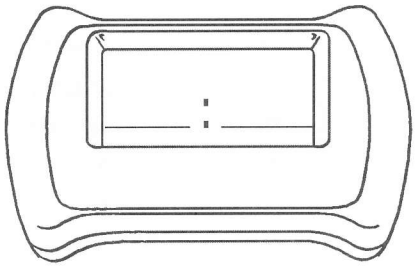

What time does this clock say?

2.

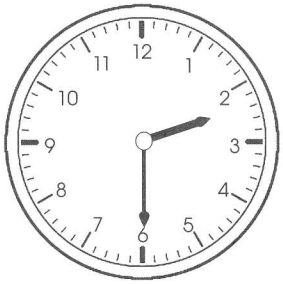

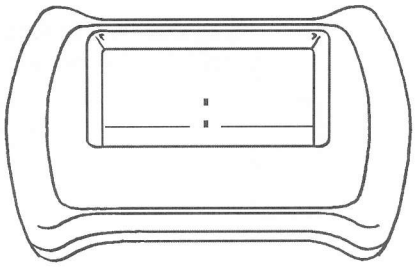

What time does this clock say?

3.

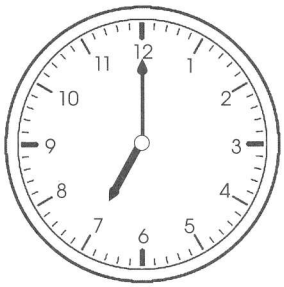

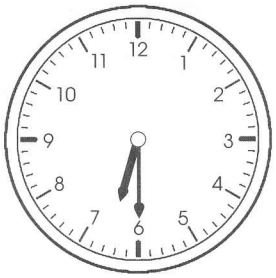

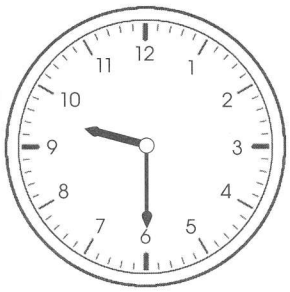

Circle the clock that shows 6:30.

4.

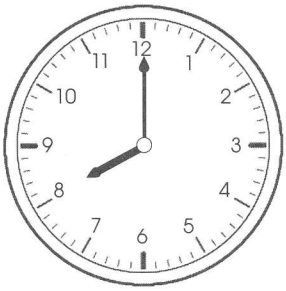

Circle the clock that shows 3:30.

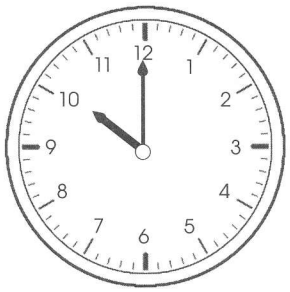

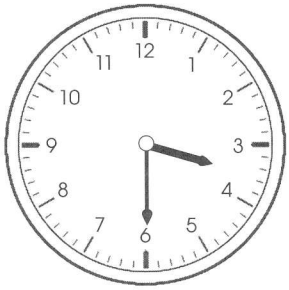